Compare the Values to $5.00

Circle the = if the amounts are the same, > greater than or < less than
How much money is in each pile?

❶

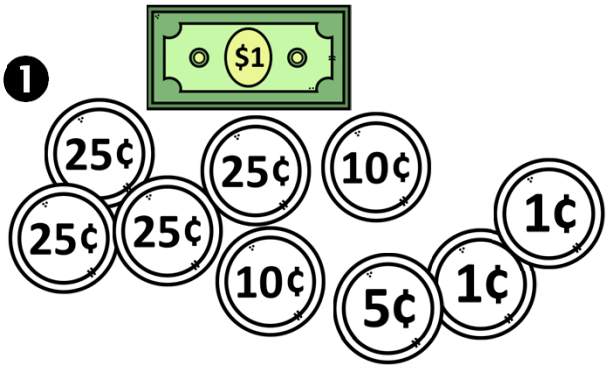

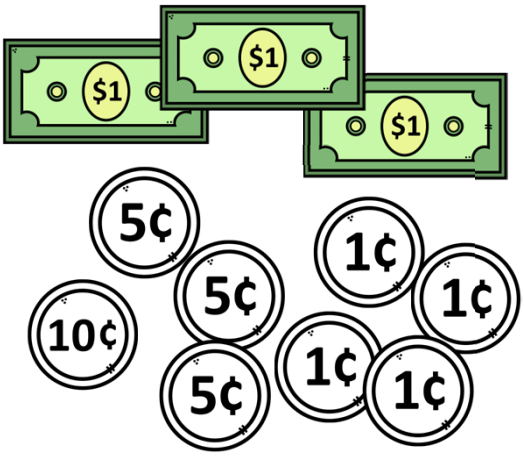

=
<
>

How much?_____ **How much?**_____

❷

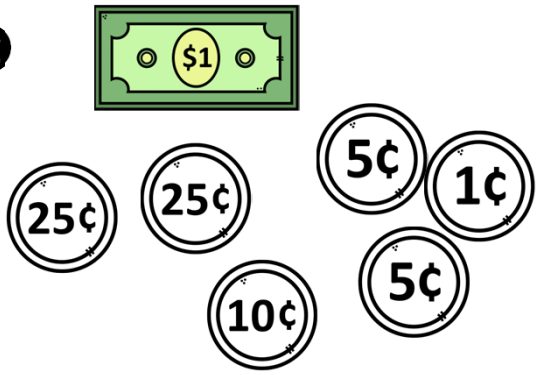

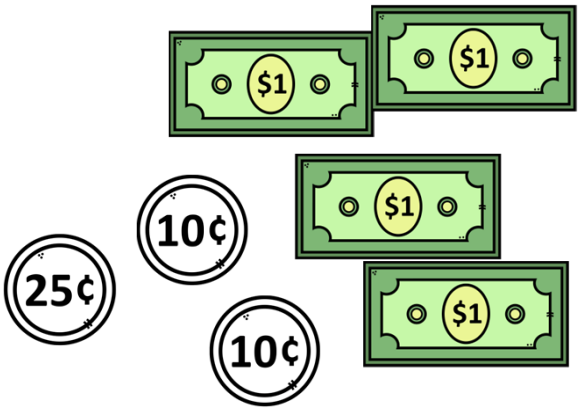

=
<
>

How much?_____ **How much?**_____

❸

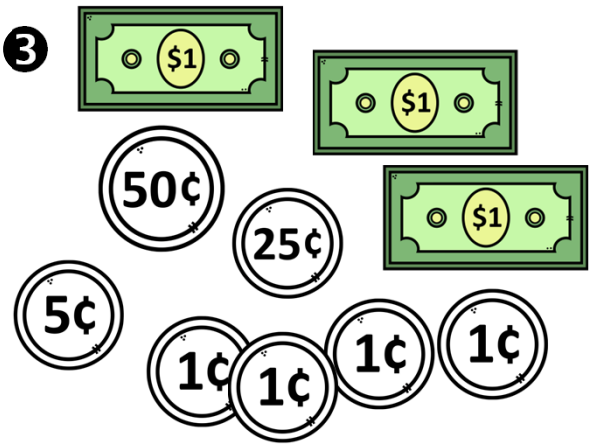

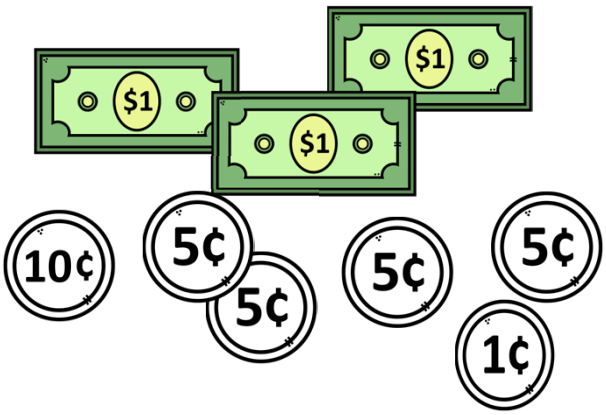

=
<
>

How much?_____ **How much?**_____

©https://worksheetplace.com Clipart: Teachers Pay Teachers LiMish Creations